NAME _____ DATE _____ PERIOD _____

Areas of Regular Polygons 1

Find the area of each regular polygon. Round to the nearest tenth.

1.

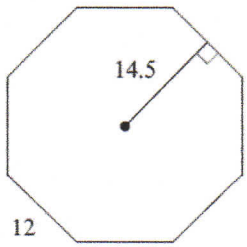

2.

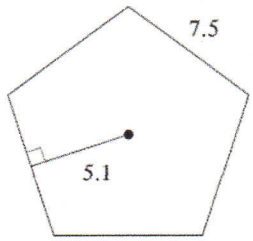

3.

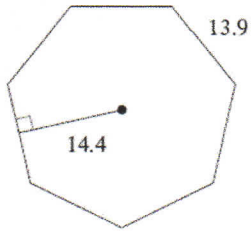

4.

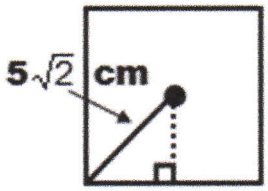

5.

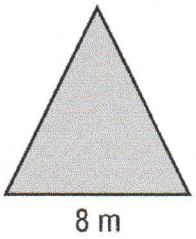

6.

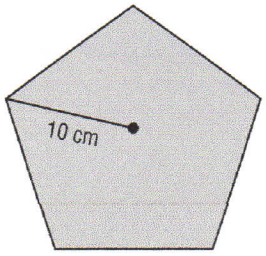

7.

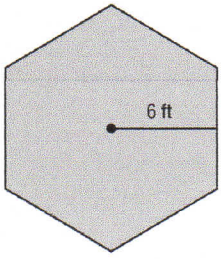

8.

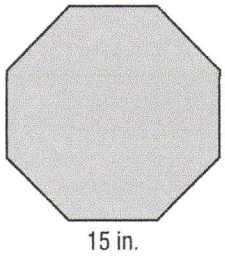

9.

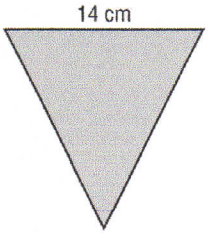

10.

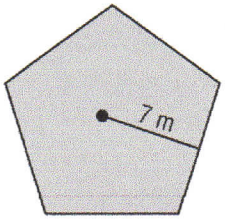